Name_____ Date: _____

Margot's Magical Maths Mat!

How many of Margot's Magical Maths problems can you complete?

1.

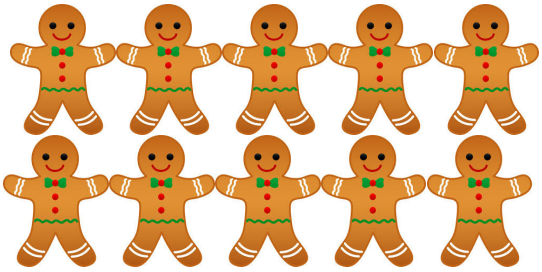

Margot has 10 gingerbread men. Can you count backwards in twos from 10?

10, _, _, _, _, _

2.

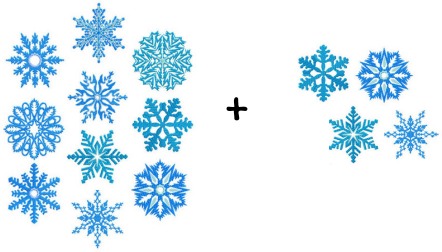

Can you help Margot complete the addition sentence to work out how many snowflakes there are?

+ = __

__ + _ = __

3. What time is Margot's party going to start?

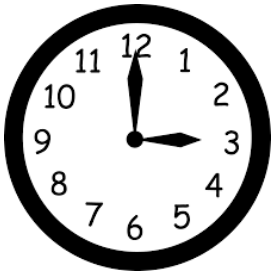

_____

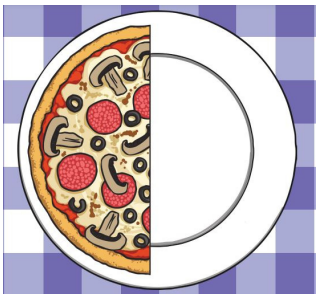

4. Margot is serving pizza at her party! What fraction of pizza is on the plate?

$\frac{\square}{\square}$

5.

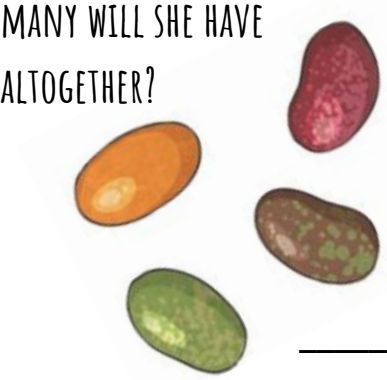

If Margot doubles her amount of jellybeans, how many will she have altogether?

_____

6. Margot is about to decorate her Christmas tree!

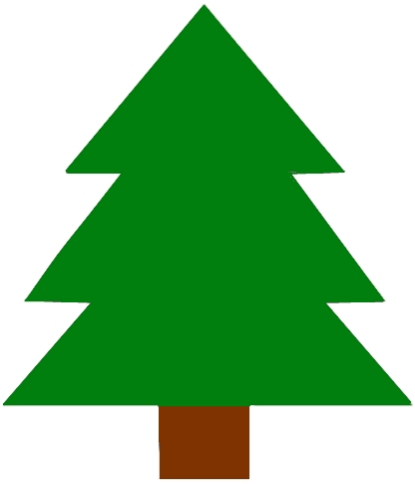

Can you draw a line of symmetry on the tree?

Filskit theatre company
Pegasus
Supported using public funding by ARTS COUNCIL ENGLAND